2D AND 3D SHAPES

What does the D stand for in 2D and 3D? _____

Things that are flat are _____

Things you see in real life are _____

Name these 2D and 3D shapes?

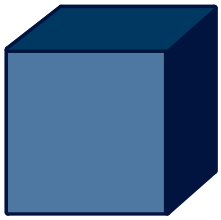

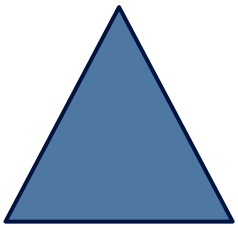

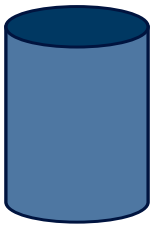

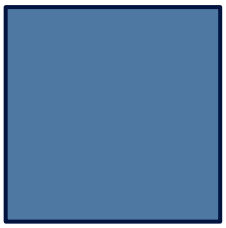

_____ _____ _____ _____

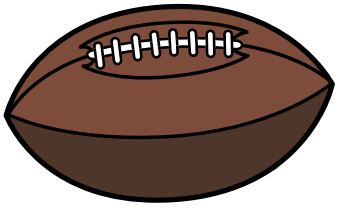

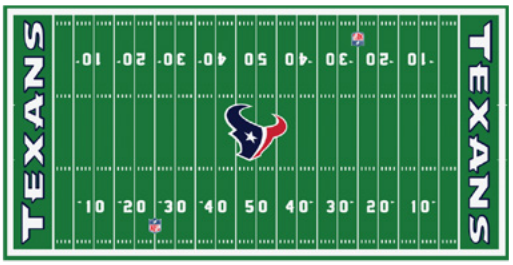

Is a football a 2D or 3D shape?
(circle one)

Is the Houston Texans field a
2D or 3D shape? (circle one)

Great job! Now, look around your classroom. What other 2D or 3D shapes do you see?

_____ Is it 2D or 3D? (circle one)

_____ Is it 2D or 3D? (circle one)

_____ Is it 2D or 3D? (circle one)